Midterm exam CS 189/289, Fall 2015

- You have **80 minutes** for the exam.
- **Total 100 points:**
  1. **True/False:** 36 points (18 questions, 2 points each).
  2. **Multiple-choice questions**: 24 points (8 questions, 3 points each).
  3. **Three descriptive** questions worth 10, 15, 15 points.
- The exam is closed book, closed notes except your one-page crib sheet.
- No calculators or electronic items.
- For true/false questions, fill in the True/False bubble.
- WARNING For multiple-choice questions, fill in the bubbles for **ALL CORRECT CHOICES (in some cases, there may be more than one). NO PARTIAL CREDIT: all correct answers must be checked and no incorrect answers should be checked.**

First name	
Last name	
SID	
First and last name of student to your left	
First and last name of student to your right	

For staff only	
T/F	/36
Multiple choice	/24
Problem I	/15
Problem II	/15
Problem III	/10
Total	/100

Notation:

X: the training data matrix of dimension (N, d), of N rows representing samples and d columns representing features.

x: an input data vector of dimension (1, d) of components x_i, i=1:d.

$\mathbf{x}^k$: a training example of dimension (1, d) is a row of X, k=1:N.

w: weight vector of a linear model of dimension (1, d) such that

$f(\mathbf{x}) = \mathbf{w}\,\mathbf{x}^T = \mathbf{x}\,\mathbf{w}^T = \sum_{i=1:d} w_i\, x_i$

y: target vector of dimension (N, 1) of components y^k.

α: weight vector of dimension (N, 1) of kernel method $f(\mathbf{x}) = \sum_{k=1:N} \alpha_k\, k(\mathbf{x}, \mathbf{x}^k)$

$k(\mathbf{u}, \mathbf{v})$: a kernel function (a similarity measure between two samples **u** and **v**).

True/False (36 points):

1. Stochastic gradient descent performs less computation per update than batch gradient descent.

   TRUE ◯ FALSE ◯

2. A function is convex if its Hessian is negative semidefinite.

   TRUE ◯ FALSE ◯

3. If N < d, the solution to $X\mathbf{w}^T = \mathbf{y}$ is unique.

   TRUE ◯ FALSE ◯

4. A support vector machine computes $P(y|\mathbf{x})$.

   TRUE ◯ FALSE ◯

5. Adding a ridge to X^TX guarantees that it is invertible.

   TRUE ◯ FALSE ◯

6. Grid search is less prone to being trapped in a local minimum than other heuristic search methods.

   TRUE FALSE ◯

7. The bootstrap method involves sampling without replacement.

   TRUE ◯ FALSE ◯

8. A non linearly-separable training set in a given feature space can always be made linearly-separable in another space.

   TRUE ◯ FALSE ◯

9. Using the kernel trick, one can get non-linear decision boundaries using algorithms designed originally for linear models.

   TRUE ◯ FALSE ◯

10. Logistic regression cannot be kernelized.

    TRUE ◯ FALSE ◯

11. Ridge regression, weight decay, and Gaussian processes use the same regularizer: $\|\mathbf{w}\|^2$.

    TRUE ◯ FALSE ◯

12. Hebb's rule computes the centroid method solution, if the target values are $+1/N_1$ and $-1/N_0$ (N_1 and N_0 are the number of examples of each class)

    TRUE ◯ FALSE ◯

13. Any kernel method can be thought of as a parametric method in a possibly infinite dimensional space.

TRUE ◯ FALSE ◯

14. Nearest neighbors is a parametric method.

TRUE ◯ FALSE ◯

15. A symmetric matrix is positive semidefinite if all its eigenvalues are positive or zero.

TRUE ◯ FALSE ◯

16. Zero correlation between any two random variables implies that the two random variables are independent.

TRUE ◯ FALSE ◯

17. The Linear Discriminant Analysis (LDA) classifier computes the direction maximizing the ratio of between-class variance over within-class variance.

TRUE ◯ FALSE ◯

18. If we repeat an experiment twice and get p-values p1 and p2, the minimum of the two p-values is the p-value of the overall experiment.

TRUE ◯ FALSE ◯

Multiple choice questions (24 points)

1. You trained a binary classifier model which gives very high accuracy on the training data, but much lower accuracy on validation data. The following may be true:

   - ○ This is an instance of overfitting.
   - ○ This is an instance of underfitting.
   - ○ The training was not well regularized.
   - ○ The training and testing examples are sampled from different distributions.

2. Okham in the 14th century is credited to have stated that one should "shave off unnecessary parameters of a model". Which of the following implement that principle:

   - ○ Regularization.
   - ○ Maximum likelihood estimation.
   - ○ Shrinkage.
   - ○ Empirical risk minimization.
   - ○ Feature selection.

3. Good practices to avoid overfitting include:

   - ○ Using a two part cost function which includes a regularizer to penalize model complexity.
   - ○ Using a good optimizer to minimize error on training data.
   - ○ Building a structure of nested subsets of models and train learning machines in each subset, starting from the inner subset, and stopping when the cross-validation error starts increasing.
   - ○ Discarding 50% of randomly chosen samples.

4. Wrapper methods are hyper-parameter selection methods that:

   - ○ Should be used whenever possible because they are computationally efficient.
   - ○ Should be avoided unless there are no other options because they are always prone to overfitting.
   - ○ Are useful mainly when the learning machines are “black boxes”.
   - ○ Should be avoided altogether.

5.

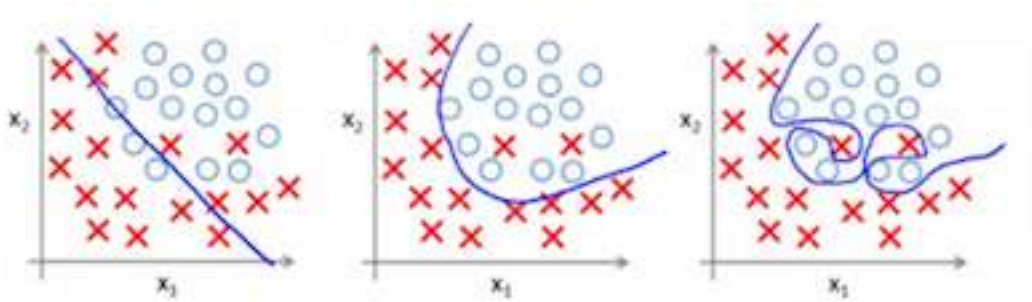

Three different classifiers are trained on the same data. Their decision boundaries are shown below. Which of the following statements are true?

   - ○ The leftmost classifier has high robustness, poor fit.
   - ○ The leftmost classifier has poor robustness, high fit.
   - ○ The rightmost classifier has poor robustness, high fit.
   - ○ The rightmost classifier has high robustness, poor fit.

6. What are support vectors:

   - ○ The examples farthest from the decision boundary.
   - ○ The only examples necessary to compute f(**x**) in an SVM.
   - ○ The class centroids.
   - ○ All the examples that have a non-zero weight α_k in a SVM.

7. Which of the following does not converge to a solution if the training samples are not linearly separable?

   - ○ Linear Logistic Regression.
   - ○ Linear Soft margin SVM.
   - ○ Linear hard-margin SVM.
   - ○ The centroid method.
   - ○ Parzen windows.

8. The number of test examples needed to get statistically significant results should be:

   - ○ Larger if the error rate is larger.
   - ○ Larger if the error rate is smaller.
   - ○ It does not matter.

Three descriptive problems

Problem I: Gradient descent (15 points).

Given N training data points $\{(\mathbf{x}^k, y^k)\}$, k=1:N, $\mathbf{x}^k$ in R^d, and labels in y^k in {-1,1}, we seek a linear discriminant function $f(\mathbf{x}) = \mathbf{w.x}$ optimizing the loss function $L(z) = e^{-z}$, for $z=y\ f(\mathbf{x})$.

Question I.1 (3 points) Is L(z) a large margin loss function? Justify your answer (a graphical justification may be useful).

Question I.2 (4 points) Derive the stochastic gradient descent update $\mathbf{w} \leftarrow \mathbf{w} + \Delta\mathbf{w}$ for L(z), where $\Delta\mathbf{w}$ is the difference between two consecutive values of $\mathbf{w}$:

Question I.3 (3 points) We call $R_{emp}(\mathbf{w}) = \sum_{k=1:N} L(z^k)$, where $z^k = y^k f(\mathbf{x}^k)$, the "empirical risk". Derive the batch gradient update for the empirical risk:

Question I.4 (3 points) Suppose you also want to include a penalty term $\lambda \|\mathbf{w}\|^2$ to the risk functional that you wish to minimize. Derive the batch gradient update for the regularized risk $R_{reg}(\mathbf{w}) = R_{emp}(\mathbf{w}) + \lambda \|\mathbf{w}\|^2$:

Question I.5 (2 points) How do you estimate λ (answer in at most 3 words)?

Problem II. Classification concept review (15 points).

Question II.

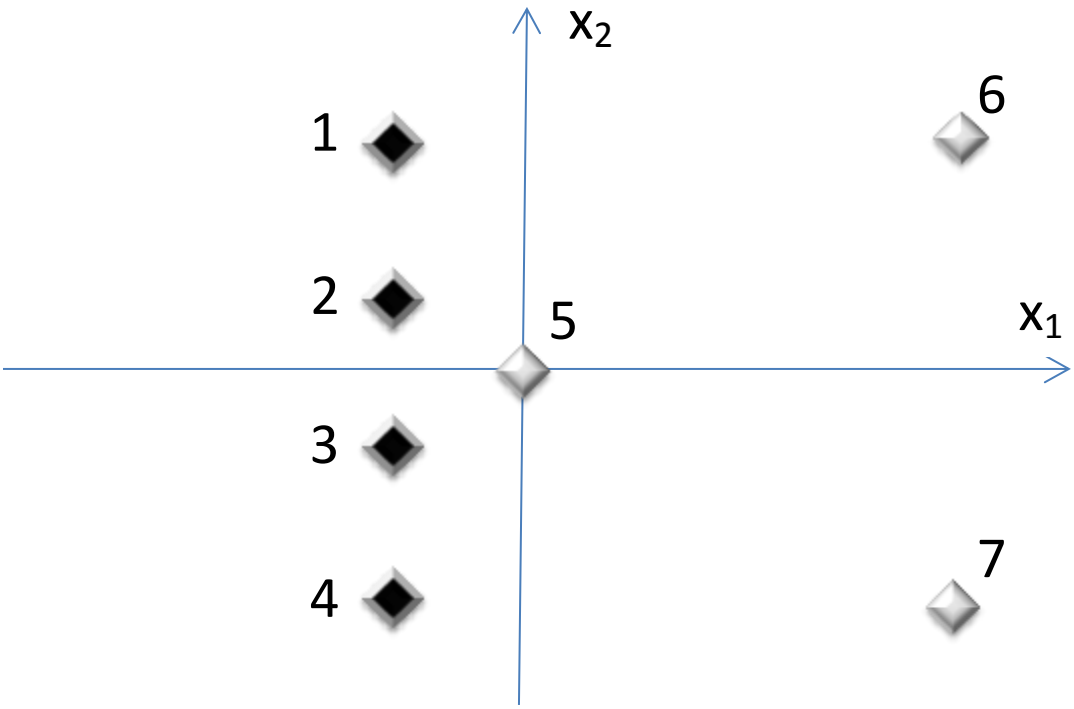

Figure 1: Data for Problem II.1 **Centroid method** question.

1. **Centroid method.** Now consider a 2-class classification problem in a 2-dimensional feature space x=[x1, x2] with target variable y=±1. The training data comprises 7 samples as shown in Figure 1 (4 black diamonds for the positive class and 3 white diamonds for the negative class). The 7 samples are also numbered for your reference.

Question II.1.A (2 points): Draw on Figure 1 the **centroids of the two classes** (mark them with a circled "+" for the positive class and a circled "-" for the negative class). **Join the centroids with a thick dashed line**. Draw the **decision boundary** of the centroid method with a **thick solid line.**

Question II.1.B (1 point) What is the **training error rate**?

Question II.1.C (2 points) Is there any sample such that upon its removal, the decision boundary changes in a manner that the removed sample goes to the other side (Answer "yes" or "no")?

Question II.1.D (2 points) What is the **leave-one-out error rate**?

Question II.

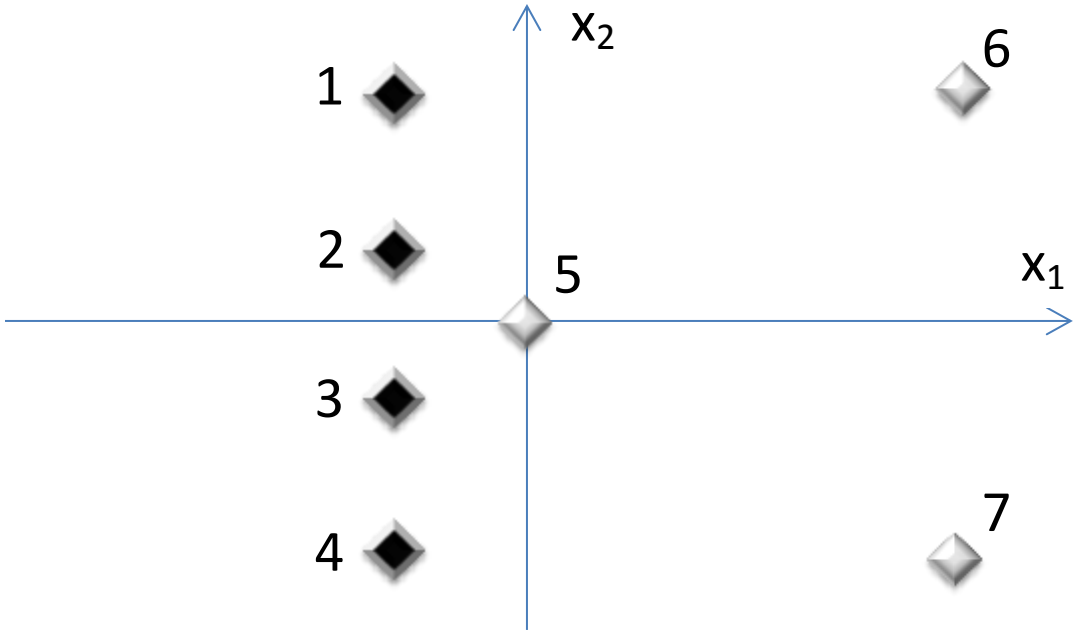

Figure 1: Data for Problem II.2 **SVM method** question.

2: **Support Vector Machine (SVM).** Consider again the same training data as in Question II.1, replicated in Figure 2, for your convenience. The "maximum margin classifier" (also called linear "hard margin" SVM) is a classifier that leaves the largest possible margin on either side of the decision boundary. The samples lying on the margin are called support vectors.

Question II.2.A (2 points): Draw on Figure 2 the **decision** boundary obtained by the **linear hard margin SVM** method with a **thick solid line**. Draw the **margins** on either side with **thinner dashed lines**. **Circle the support vectors.**

Question II.2.B (1 point) What is the **training error rate**?

Question II.2.C (1 point) The removal of which sample will change the decision boundary?

Question II.2.D (2 points) What is the leave-one-out error rate?

Question II.2.E (1 point) A method is more robust if the difference between training error and leave-one-out error is smaller. **Which of the two methods (centroid or SVM) is more robust**?

Question II.3.F (1 point) A method has a better fit is it has a smaller training error. **Which of the two methods has the best fit**?

Problem III. Newton-Raphson for least-square regression (10 points)
[Hard problem, attempt only if you have time.]

In this problem, we will derive an optimization algorithm which we did not study in class, called the ***Newton-Raphson*** algorithm. The algorithm makes updates in a manner that often allows reaching the solution faster than regular gradient descent.

Suppose we start with an initial value of a (1, d) vector $\mathbf{w}$ that we call $\mathbf{w}^{(0)}$. We know that the first order Taylor approximation of $\nabla_{\mathbf{w}}R(\mathbf{w}^{(1)})$, at the point $\mathbf{w}^{(0)}$ is:

$$\nabla_{\mathbf{w}}R(\mathbf{w}^{(1)}) = \nabla_{\mathbf{w}}R(\mathbf{w}^{(0)}) + (\mathbf{w}^{(1)} - \mathbf{w}^{(0)})\ \nabla_{\mathbf{w}}{}^{2}R(\mathbf{w}^{(0)})$$

<u>Question III.1</u> (3 points). We want to minimize $R(\mathbf{w}^{(1)})$ using this approximation of $\nabla_{\mathbf{w}}R(\mathbf{w}^{(1)})$. Find the update equation for the value of $\mathbf{w}^{(1)}$. This is called the Newton-Raphson update. Notes: This is not a trick question, you just have to solve for $\mathbf{w}^{(1)}$ after equaling $\nabla_{\mathbf{w}}R(\mathbf{w}^{(1)})$ to 0. You can assume that the (d, d) Hessian matrix $\nabla_{\mathbf{w}}{}^{2}R(\mathbf{w}^{(0)})$ is invertible.

Question III.2 (4 points). Consider now the linear regression problem: We are given a training data matrix X of dim (N, d) and a target vector **y** of dim(N, 1) and want to find a weight vector **w** of dim (1, d) such that $f(\mathbf{x}) = \mathbf{x}\,\mathbf{w}^T$ approximates **y** best, in the least square sense. The risk functional is: $R(\mathbf{w}) = (X\mathbf{w}^T - \mathbf{y})^T (X\mathbf{w}^T - \mathbf{y})$. We will assume that we are in the "regression case" N>d and that the Hessian is invertible. Find the Newton-Raphson update for $\mathbf{w}^{(1)}$.

Question III.3 (3 points). Recall the solution to the problem we found in class using the normal equations or the solution found by solving for $\nabla_{\mathbf{w}} R(\mathbf{w}) = 0$ directly. Compare with the solution obtained in question (2). How many iterations of the Newton-Raphson update do we need to perform for linear regression?